Use the graph to solve.

Time Spent on Homework

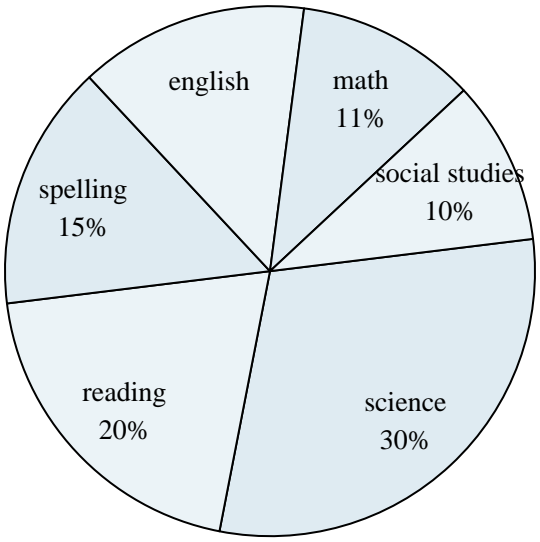

1) What is the combined amount of time spent on spelling and social studies?

2) The most time was spent on which subject?

3) What percent of the time was spent working on reading?

4) The least time was spent on which subject?

5) Which two subjects accounted for about half the time spent?

Favorite Game Character

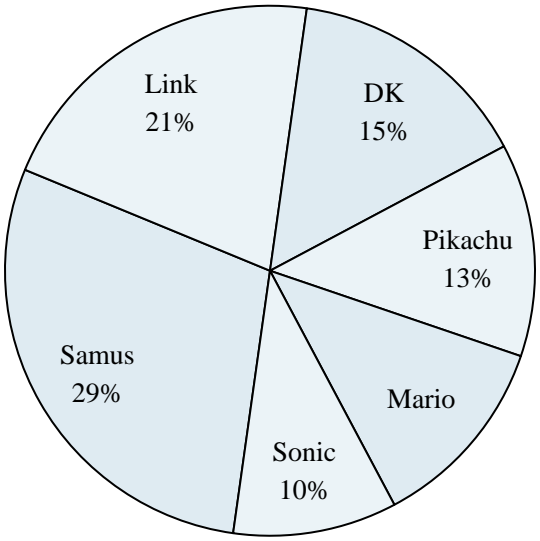

6) What percent of people said DK was their favorite?

7) Which two characters did about half the people say was their favorite?

8) What percent of people said either Pikachu or Mario was their favorite?

9) Which character was the least popular?

10) Which character was the most popular?

Answers

1. _____
2. _____
3. _____
4. _____
5. _____
6. _____
7. _____
8. _____
9. _____
10. _____

1-10	90	80	70	60	50	40	30	20	10	0

Reading a Pie Graph

Name: **Answer Key**

Use the graph to solve.

Time Spent on Homework

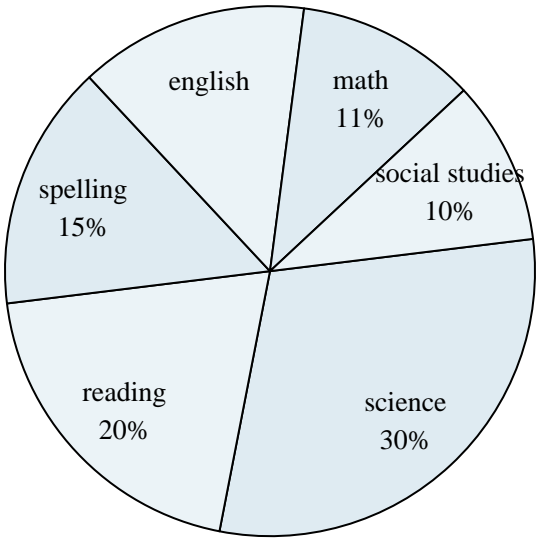

1) What is the combined amount of time spent on spelling and social studies?

2) The most time was spent on which subject?

3) What percent of the time was spent working on reading?

4) The least time was spent on which subject?

5) Which two subjects accounted for about half the time spent?

Favorite Game Character

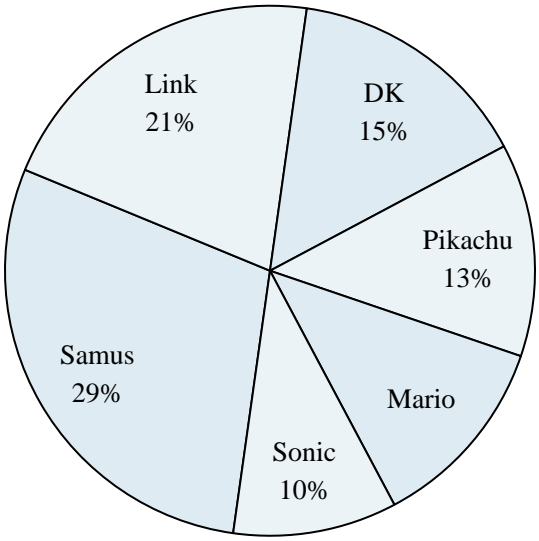

6) What percent of people said DK was their favorite?

7) Which two characters did about half the people say was their favorite?

8) What percent of people said either Pikachu or Mario was their favorite?

9) Which character was the least popular?

10) Which character was the most popular?

Answers

1. **25%**
2. **science**
3. **20%**
4. **social studies**
5. **science & reading**
6. **15%**
7. **Samus & Link**
8. **25%**
9. **Sonic**
10. **Samus**

1-10	90	80	70	60	50	40	30	20	10	0